DAV Public School, Sector-49, Sainik Colony, Faridabad
Holiday Assignment
Subject -English
Class – VIII
2023-24

"Homework teaches students to work independently and develop self-discipline. It encourages them to take initiative and responsibility for completing a task."

- Make your holidays a time to be more creative and productive .
- Read English newspaper daily and listen to English news , programmes and interesting talk shows.
- It is the right time to learn something new. Join some hobby classes, learn music or any musical instrument, join swimming classes or any sports academy.
- Converse in English to improve your speaking skills .
- Write an article or poem on A4 size sheet for school emagazine 'Sankalp'.

Let's explore Manipur and Haryana.
Manipur has a rich cultural past and Haryana is our home state. So let's compare the two creatively and prepare a project on: "Folk Tales"
Write a folk tale from Haryana and a folk tale from Manipur in the common scrap book file. Also paste some beautiful pictures related to the tales.
This activity will be assessed as the Art – Integration Activity and contains marks.

Enjoy the holidays in the lap of the nature and not with devices. Happy Holidays….!

1. Read the following passage carefully and answer the questions that follow:

1. Like millions of other teenagers my 14 years old daughter Kitty is often to be found on sofa, lap-top on her knees, checking facts for the essay she's writing. The TV is on and occasionally she scrolls through face book. She sends SMS, makes calls on her mobile and takes her i-pod headset on and off.

2. To me and to most of other parents this seems an impossible way to work. How can you think with all noise? We yell, Homework used to be something to be done in silence with all the distractions firmly removed. Yet for Kitty and her peers, this is normal. The question a lot of experts are now asking is how is this way of working affecting their brains.

3. Kitty and her friends aren't the only ones exposed daily to terabytes of information. Research shows that office workers are interrupted every three minutes by their phones, computers or colleagues. Self-styled road warriors are permanently reachable through their mobiles while they simultaneously (and illegally) drive, talk and listen to the radio. Some feel silence and undivided attention have become the most precious commodities in the world. I

4. Mnemonic devices are tricks people use to help themselves remember information. Using visual images are common, such as picturing a flower to remember the name Lily. You may find a chunking technique useful, particularly when trying to remember numbers. For example, it is easier to remember a phone number with hyphens rather than trying to remember all of the digits together Rhymes, alliteration and acronyms are other mnemonic devices that are useful in remembering information.

5. Adequate sleep also improves your ability to remember. You might think taking a nap may make yougroggy, and so opt for a cup of coffee instead. However, sleep is essential for memory consolidation. A2008 study by Sara Mednick and colleagues at the University of California-San Diego showed people whohad a short nap had better memory than those who took caffeine and stayed awake.

Attempt all the questions given below:

(a) In what condition did the older generation work?
(b) What have become the most precious commodities in the modern world?
(c) Which are the mnemonic devices used to remember information?
(d) What is essential for memory consolidation?

(e) The phrase 'precious commodity' means (para 3)
(i) a useful or valuable thing (iii) a worthless object
(ii) a rare object (iv) a special thing

(f) The following statements are marked Assertion (A) and Reason (R). Read the statements and choose the correct option:

(A) Adequate sleep also improves your ability to remember.
(R) people who had a short nap had a better memory than those who took caffeine and stayed awake.
(i) Both (A) and (R) are true, but (R) is not the correct explanation of (A).
(ii) Both (A) and (R) are true, and (R) is the correct explanation for (A).
(iii) (A) is true, but (R) is false.
(iv) (A) is false, but (R) is true.

(g) Identify the appropriate and the most effective way to study from the pictures given below:

(i) 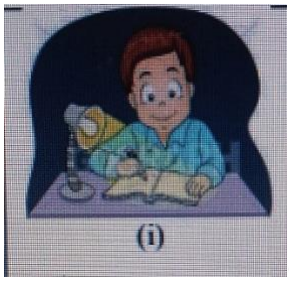

(ii) 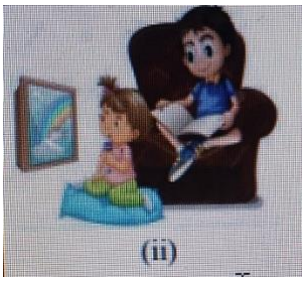

(iii) 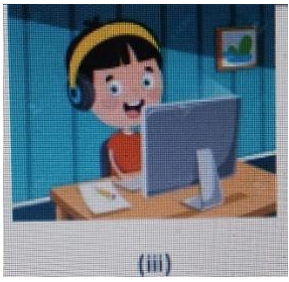

(iv) 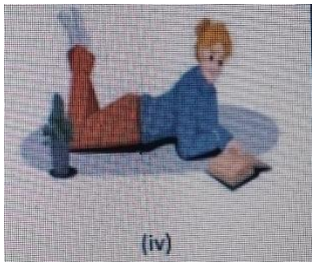

(h) Which of the following statements is TRUE in the context of the passage?

(i) Taking a nap makes you groggy.
(ii) Adequate sleep also improves your thinking skills.
(iii) Working with all the distractions is very common for today's' children
(iv) Caffeine helps to improve memory.

(i)If technology never existed which of the following would happen:

1) We wouldn't be able to access online courses
2) Communication would be much more easier, faster and effective.
3) The world would be slightly more peaceful place.
4) Less of psychological and physical issues

(i) 1,2,3 (ii) 3,4,1 (iii)2,3,4 (iv) 3,1,2

(j) Select the optionwhich gives the WRONG combination of the words given in the two tables:

(i) caffeine better memory
(ii) Chunking Techniqueremembering numbers
(iii) adequate sleep improves the ability to remember
(iv) acronymsremembering information

(k) Find a word from the following which means 'amethod to improvememory. (para.4)

(i) terabytes (ii) acronyms (iii) mnemonic (iv) precious

(l) Pick out a word from the following which means the OPPOSITE of 'Adequate' (para 5)

(i) sufficient (ii) insufficient (iii) enough (iv) valuable

(m) Pick the option that correctly classifies fact/s and the Opinion/s-

(1)Teenagers spend more time on laptop.
(2)Staying alone without any disturbance is a bliss.
(3)It's normal for today's generation to work with distractions.
(4)People remember information using the mnemonic devices.

(a) (i) F-1,2,3 and 0-4 (b) (ii) F-2,1 and 0-3,4
(c) (iii) F-2 and 0-1,3,4 (d) (iv) F-13and 0-2,4

2. Arrange the following sentences in correct sequence.
A. (i) Sort your clothes by color and fabric type before washing them

(ii) Hand-wash your clothes in a bucket of water mixed with mild detergent.

(iii) Pick the best detergent for your wash load.

(iv) Choose the water temperature, wash cycle, and load size settings

B. (i) The ripples looked enchanting in the light of the Sun.

(ii) We went to the pond.

(iii) We flung stones to create ripples.

(iv) We stood knee-deep in the muddy water of the pond.

3. **The following passages have not been edited. There is an error in each line against which a numeral is given. Write the incorrect word and the correction in the space provided. Remember to underline the word that you have supplied.**

		INCORRECT WORD	CORRECT WORD
Folk tales offer a lot of advice. Most of it	(a)	_____	_____
Deliver the message quite clearly. There is	(b)	_____	_____
About Birbal not been allowed to	(c)	_____	_____
Attend the king free lunch. The reason	(d)	_____	_____
Was that he was not dress properly. This	(e)	_____	_____
Happened in spite of its intellectual	(f)	_____	_____
Abilities. The story conveys an advice:	(g)	_____	_____
"Don't judge a book with its cover,"	(h)	_____	_____

4. Fill in blanks in the passage given below with the appropriate form of the verb given in brackets.

A. I _____ (a) (realize) that I _____ (b) (know) one of the two men by sight, and I _____ (c) (spend) a few seconds thinking why he _____ (d) (seek) me out on a Sunday afternoon.
During this pause, three small boys _____ (e) (walk) up the passage from the house behind me, _____ (f) (thread) a way around me and the two men outside, and silently _____ (g) (climb) like cats up into a tree in the middle of the lawn outside. There, the three figures _____ (h) (rest), _____ (i) (become) immobile, _____ (j) (lie) on their stomachs, deep in a secret game.

B. Two carpenters _____ (a) (work) on Mr. Sharma's roof. When they _____ (b) (stop) work at 6 p.m., they _____ (c) (leave) their ladder _____ (d) (lean) against the house. At 7 p.m., Raju, a thief passed by the house and _____ (e) (see) the ladder. The house _____ (f) (be) now empty as Mr. and Mrs. Sharma _____ (g) (go) to the market. Raju _____ (h) (climb) up the ladder _____ (i) (get) in through a first-floor window, and _____ (j) (go) straight to the main bed room where he stole all of Mrs. Sharma's jewelry.

C. They (a) _____ (be) the best cartoons ever... Mickey Mouse, Pink Panther, and even Transformers! They have been a popular cartoon series for more than 50 years. Recently, Superman, Ultraman, Spiderman and Batman have now (b) _____ (make) into films and all these have an impact on children. Children (c) _____ (tend) to imitate their superheroes. Today, new types of cartoon (d) _____ (enter) the industry, such as Ben Ten, Angry Birds and our own local production, Upin and Ipin. There are many types of merchandise, such as stickers, school bags, key-chains, stationery, mugs and shirts (e) _____ (portray) these cartoon characters. It (f) _____ (be) good business even though we get more pirated stuff than the original on shelves.

डी.ए.वी. पब्लिक स्कूल,सैनिक कॉलोनी, फरीदाबाद

कक्षा आठवीं (2023-24) विषय हिंदी

(ग्रीष्मावकाश कार्य)

नोट - कार्य सुलेख में व्यवस्थित रुप में करें।
प्रश्न 5 और 6 हिंदी की कॉपी में लिखे एवं याद करें।

प्रश्न 1 निम्नलिखित शब्दों के तत्सम या तद्भव रूप बदलकर लिखो -

जीभ ---------

मिट्टी ---------

काठ ----------

सप्त ----------

घर ----------

निद्रा ----------

घी ----------

दही ----------

मोर ----------

प्रश्न 2. दो- दो पर्यायवाची लिखो -

हवा ----------

अरमान ----------

किरण ----------

पेड़ ----------

स्वर्ण ----------

जल ----------

उपहार ----------

प्रश्न 3. मुहावरों के अर्थ लिखकर वाक्य बनाओ-

दंग रहजाना

कान भरना

घी के दिए जलाना

रात- दिन एक करना

फूला ना समाना

आकाश पाताल एक करना

प्रश्न 4. विराम चिन्ह लगाइए -

1. मां ने पूछा इतनी देर कहां लगा दी
2. वाह ये साइकिल तो बहुत सुंदर है
3. सुहानी प्रिया स्वाति और शैलजा पिकनिक मनाने जा रही हैं

4. छि कितना गंदा पानी है
5. जीवन में सुख दुख तो धूप छाँव की तरह आते जाते रहते हैं
6. आपका दिन मंगलमय हो

प्रश्न 5 अपने क्षेत्र में जल संकट से होने वाली असुविधा का वर्णन करते हुए विद्युत अधिकारी को पत्र लिखो।

प्रश्न 6. 'ईमानदारी -एक सर्वोत्तम गुण ' विषय पर अनुच्छेद लिखो।

रचनात्मक गतिविधि - (5 अंक)

प्रश्न 7. हरियाणा और मणिपुर के 4-4 धार्मिक स्थलों के चित्र एवं संक्षिप्त जानकारी स्क्रैप बुक में दीजिए ।

प्रश्न 8. दो आदिवासी नेताओं की सचित्र संक्षिप्त जानकारी A4 साइज शीट पर लिखें।

D.A.V PUBLIC SCHOOL (SEC – 49)
SESSION 2023-24
Summer – Holiday Homework

Instructions:

1. Do both the activities should be in seperate A-4 size sheet ,make them colourful as these acivities will be taken on M.A and S.E.
2. Do Assignment in sepearate note-book.
3. Keep all this material in folder with your name,section and roll number.

ASSIGNMENT

Q1. An electric pole ,20 m high,cast a shadow of 15 m.Find the height of th shadow of 24m under the similar conditions.

Q2. A farmer has enough food to feed 20 animals in his cattle for 6 days. How long would the food last if there were 10 more animals in his cattle?

Q3.A betch of bottle were packed in 25 boxes with 12 bottles in each box.If the same batch is packed using 20 bottles in each box, how many boxes would be filled?

Q4. A hostel had rations for 60 days for 500 students. After 12 days ,300 more students join the hostel. How long will remaining rations last ?

Q5. A train 360 m long is running at a speed of 45 km/hr. What time will it take to cross a 110 m long bridge.

Q6. b varies inversely as 'a' and when a = 10, b = 5, find

I) b , when a = 20

ii) a , when b = 3/2

Q7. If 'p' and 'q' vary inversely ,find the value of l and m from the table.

p	78	l	42
q	39	55	m

Q 8.

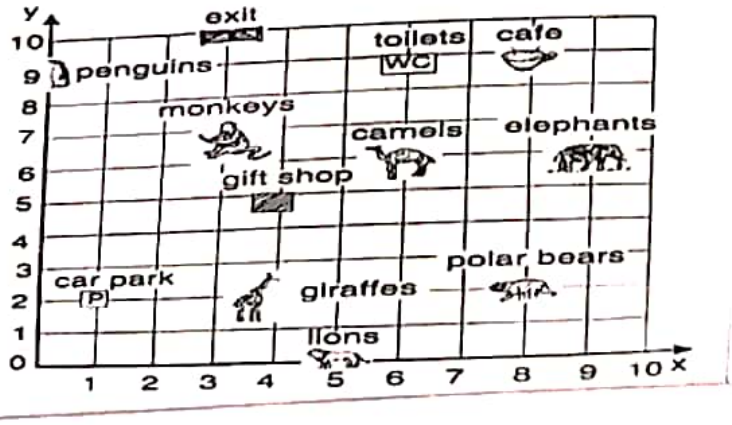

Look at the map of the Zoo. What can be found at:

1. a) (8,2) b) (4,5) c) (8,9)
   d) (5,0) e) (4,2) f) (1,2)

2. What are the coordinates of:
   a) the exit b) the camels c)the elephants
   d) the monkeys e) the penguines

Scanned with CamScanner

ENRICHMENT ACTIVITY – SQUARE AND SQUARE ROOT- CUBE AND
CLASS – 8 (2023-24)
MATHEMATICS

Follow the letters by going through the question below the starting letter **WHOSE** answer lies above another letter one by one and hence finding the hidden quote.

START	900	4	15	121	8	20	30	3600
O	T	O	B	N	A	I	Y	E
11^2	$\sqrt{1600}$	$\sqrt{36}$	4^2	$\sqrt[3]{125}$	$\sqrt[3]{27}$	9 squared	7 X7	10^3

27	3	225	400	36	14	64	13	9
E	H	E	R	T	O	L	A	I
$\sqrt{121}$	$\sqrt{169}$	50 squared	1^3	END	5^2	3 cubed	$\sqrt{225}$	30^2

81	2	1000	40	6	5	16	10	7
T	U	S	,	Q	C	I	T	B
$\sqrt{49}$	8^2	$\sqrt{64}$	$\sqrt{400}$	13^2	$\sqrt{144}$	6 squared	$\sqrt[3]{64}$	15^2

169	12	25	1	2500	49	11
U	E	M	N	C	O	A
$\sqrt{81}$	$\sqrt{900}$	60^2	$\sqrt{100}$	$\sqrt{196}$	$\sqrt{4}$	20X20

ART INTEGRATED PROJECT WORK

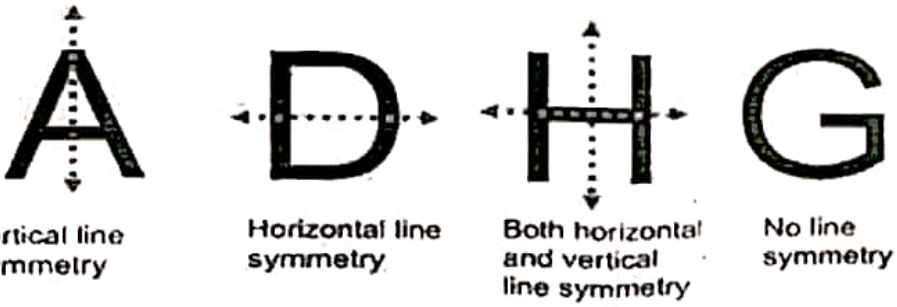

Write " MANIPUR" and " HARYANA" (in capital letters) on two different A4sheets (landscape layout). Now draw lines of symmetry for each letter.Also write the number of lines of symmetry of each letter below it.

Scanned with CamScanner

DAV PUBLIC SCHOOL SEC49 SAINIK COLONY FARIDABAD
HOLIDAY HOMEWORK SESSION : 2023-24.
SUBJECT SCIENCE CLASS 8

PHYSICS

Source based

An archer stretches her bow while taking aim at the target. She then releases the arrow, which begins to move towards the target. But she fails to aim target and arrow falls on earth.

Based on this information fill up the gaps in the following statements using the following terms:
muscular, contact, non-contact, gravitational force, friction, shape, opposite

(a) To stretch the bow, the archer applies a force that causes a change in its ..... .

(b) The force applied by the archer to stretch the bow is ..... force.

(c) The force responsible for a change in the state of motion of the arrow is an example of a ..... force.

(d) The direction of motion of Arrow After Releasing is...,.....to the direction of applied force.

e) Arrow after travelling some distance falls on the Earth due to .....force which is an example of.....,. force

- **Draw a flowchart on an A4 sheet depicting various types of forces**
- **ON AN A4 SHEET PASTE SOME PICTURES OR DRAW CARTOONS TO BRING OUT THE DIFFERENCE BETWEEN FORCE AND PRESSURE.**

ART INTEGRATION ACTIVITY

CHEMISTRY

Compare the renewable and non-renewable sources of energy in Haryana and Manipur on A4 sheet using information,pictures,diagrams.data etc (atleast two sources)

BIOLOGY

Draw the diagram of plant cell and animal cell on A-4 sheet using the materials available at home. e.g wool, thread, Matchstick , buttons etc.

Scanned with CamScanner

CHEMISTRY

Energy Resources Word Search

R A E L C U N U M L B V G L D L J
U O N G I N V A G R C K Q K M L X
R R E L B A W E N E R N O N I I R
C A D U Y T I C I R T C E L E R E
O L G L O B A L W A R M I N G D B
A O Q H Y D R O E L E C T R I C Q
L S U J J N O I T U L L O P N H B
B S J L X F R E N E W A B L E W Y
X G B I O M A S S L O C M Q Q K Z
U E K D S S I X W U A M F J U R M
N H Q H H L A M R E H T O E G Y T
J Y D H W A R N Y B I I C W L W M
N A T U R A L G A S F X J P I I P
T B V X R V L O J K L X A U O N E
L E U F L I S S O F L A G N Z D D
S O G R E E N H O U S E G A S E S
Y P E T R O L E U M L N V V X E R

BIOMASS
COAL
DRILL
ELECTRICITY
FOSSILFUEL
GEOTHERMAL
GLOBAL WARMING
GREENHOUSEGASES
HYDROELECTRIC
NATURALGAS
NONRENEWABLE
NUCLEAR
OIL
PETROLEUM
POLLUTION
RENEWABLE
SOLAR
WIND

Scanned with CamScanner

DAV PUBLIC SCHOOL, SECTOR- 49, FARIDABAD
Holidays Homework
Class- VIII
Session -(2023-24)
Subject: Social Science

🌼Vacation time! How great it feels to have time for some creative work full of information. . Enhance your practical knowledge while preparing the project based on real life situation

Prepare a Project on the basis of following guidelines:

1.The total length of the project report should not be more than 10 pages .

2. The project should be hand written and creative.

3.The project report should be presented in a neatly bound folder .

4. Art integration activities to be included: bar graph, picture pasting, drawing, newspaper clippings.

5. The project report should be developed and presented in the following order,

a) Cover page:- showing project title, student's information ,school name and session.

b) List of Contents:- with page numbers

c) Acknowledgement:- acknowledge the person or resources who have helped.

d) Relevant headings.

e) Summary and conclusion.

f) Bibliography: should have the title, author, publisher and if a website the name
of the website with a specific link which has been used.

1.Project work

Prepare a project file in your scrapbook on various power plants **in Haryana and Manipur state. [solar energy, wind energy, Thermal power, Hydel power, Nuclear power plants]. OPT any three power plants.Complete your project under the following points-**

Location

Size

Source of energy

Output

Areas covered

Related pictures

Transport facilities

2. Water is an important resource for mankind. In the present day scenario we all are facing problems related to water level all over the world. This problem is more acute in our country, so it's high time that we should conserve the water for today and the future.
You are supposed to write a slogan for the importance and conservation of water on in scrap book

3. Create a social advertisement on the importance of the right to vote. It's our fundamental right and we are very lucky that we are entitled to the right to vote without any discrimination. It's the moral responsibility of everyone to cast your vote. You can make it on an A4 Size sheet.
4. Collect Information about social reformers who worked hard for the upliftment of Indian society during our freedom struggle. Complete your work in scarb book, Under the following points -
Name and picture of Social Reformers
Region
Field OR work Area
Achievements.

Enjoy your Summer Vacations stay safe and get ready for periodic test-1

डी. ए .वी. पब्लिक स्कूल सैक्टर - **49** फरीदाबाद
ग्रीष्मकालीन अवकाश कार्य **(2023-24)**
कक्षा - अष्टमी , विषय - संस्कृत

नाम **– – - —**---------- अनुक्रमांक **—**------कक्षा - **—**---------- वर्ग **—**----------

प्रश्न **1-** अधोलिखितानि गद्यांशानि पठित्वा प्रश्नान् उत्तरत-
ग्रीष्मकालः सुखदस्य वसन्तकालस्य पश्चात् आगच्छति। मानवाः पशु-पक्षिणः वृक्षाः, पादपाः चापि प्रखर-तापेन व्याकुलाः भवन्ति। केचित्, केचित् गृहे वातानुकूलितेषु कक्षेषु तिष्ठन्ति । नद्यः, सरोवराः, तडागाः च शुष्यन्ति। सर्वत्र जलस्य अभावः दृश्यते । परं यदि ग्रीष्म-कालस्य प्रचण्डः तापः न स्यात् तर्हि मेघाः कथं भविष्यन्ति। मेघान् विना कुतः वृष्टिः ? ग्रीष्मकालस्य प्रभावात् एव वर्षा-ऋतुः आगच्छति। ग्रीष्मकाले गुलमोहर - मल्लिका-मालती-पादपेषु सुगन्धमयानि श्वेतानि पुष्पाणि विकसन्ति ।

क)एकपदेन उत्तरत-

1. ग्रीष्मकालः कस्य कालस्य पश्चात् आगच्छति ? —----------

2. जनाः किमर्थं पर्वतस्थलेषु गच्छन्ति ? —----------

3. ग्रीष्मकाले कस्य अभावः दृश्यते ? ----------

ख) पूर्णवाक्येन उत्तरत-

1- श्वेतानि पुष्पाणि कुत्र विकसन्ति ?
—----------

2- ग्रीष्मकाले केषु वृक्षेषु रक्तानि पुष्पाणि आगच्छन्ति ?
—----------

3- ग्रीष्मकाले कस्य आतपः प्रखरः वर्तते ?
—----------

ग) अस्य गद्यांशस्य उचितं शीर्षकं लिखत ? —----------

घ) निर्देशानुसारम् उत्तरत -

1- ' रक्तानि पुष्पाणि ' अनयोः पदयोः विशेष्य पदं किम् अस्ति ?
क) रक्तानि ख) पुष्पाणि ग) पदयोः

2- 'जनाः विहाराय पर्वतस्थलेषु गच्छन्ति।' अस्मिन् वाक्ये कर्तृपदं किम् अस्ति?
क) जनाः ख) पर्वतस्थळेषु ग) गच्छन्ति

3- 'वृक्षेषु रक्तानि पुष्पाणि अतीव शोभन्ते ।'अस्मिन् वाक्ये क्रियापदं किम् अस्ति?
क) वृक्षेषु ख) पुष्पाणि ग) शोभन्ते

4- ' शीतकालः ' इति पदस्य विपरीतार्थक पदं गद्यांशात् चिनुत ।
क) ग्रीष्मकालः ख) वसंतकालस्य ग) वर्षाकालस्य

2. भारतवर्षः कृषिप्रधान देशः । अत्र कृषकाः कृषि-कार्यं कुर्वन्ति अन्नानि च उत्पादयन्ति। अन्नं विना कुतः जीवनम् ? कृषिकार्यं विना च कथम् अन्नानाम् उत्पादनम् भवेत् ? अतः ग्रामाणां कृषकाणां च महत्त्वम्। केचित् ग्रामीणाः स्वे-स्वे गृहे स्थित्वा कार्याणि कुर्वन्ति। यथा लौहकाराः लौहकार्यम् कुर्वन्ति, कुम्भकाराः घटान् रचयन्ति, तक्षकाः काष्ठेन मञ्चकान्, फलकान् आसन्दिकाः च रचयन्ति। अनेकेषु ग्रामेषु विद्युत्-सुविधा न अस्ति। जलानाम् अभावे कृषिः अपि इष्टम् फलं न ददाति। वस्तुतः ग्राम्य-जीवनम् अति कठिनम्। परम् ग्रामीणाः अल्पेन एवं सन्तुष्टाः भवन्ति।

क) एकपदेन उत्तरत-

1- भारतवर्षः कीदृशः देश: ? —----------

2. के अन्नानि उत्पादयन्ति ? —----------

3. कः घटान् रचयति ? —----------

ख) पूर्णवाक्येन उत्तरत-

1- जलाभावे का इष्ट-फलं न ददाति ?
—----------

2. तक्षकाः किं कुर्वन्ति ?
—----------

3- भारतवर्षे अनेके जनाः कुत्र निवसन्ति ?
—----------

ग) अस्य गद्यांशस्य उचितं शीर्षकं लिखत ? —----------

घ) निर्देशानुसारम् उत्तरत -

1- 'कृषकाः कृषि-कार्यं कुर्वन्ति ।' अस्मिन् वाक्ये क्रियापदं किम् अस्ति?
क) कृषिकार्यं ख) कुर्वन्ति ग) कृषकाः

2-' अनेकेषु ग्रामेषु' अनयोः पदयोः विशेषण पदं किम् अस्ति?
क) अनेकेषु ख) पदयोः ग) ग्रामेषु

3- 'ग्रामीणाः अल्पेन एवं सन्तुष्टाः भवन्ति।' अस्मिन् वाक्ये कर्तृपदं किम् अस्ति?
क) सन्तुष्टाः ख) ग्रामीणाः ग) भवन्ति

4- ' असन्तुष्टाः' इति पदस्य विपर्यय पदं गद्यांशे किम् अस्ति?
क) इति ख) अस्ति ग) सन्तुष्टाः

प्रश्न 2-क) भवान् रमेशः अस्ति । परीक्षापरिणामस्य विषये स्वपितरं प्रति लिखिते अस्मिन् पत्रे मञ्जूषाया: उचितपदानि चित्वा रिक्तस्थानानि पूरयत-

छात्रावासतः
1……

दिनाङ्कः
आदरणीय पितृमहोदय !
(2) ……..

शुभं समाचारम् अस्ति यत् मम अर्धवार्षिक्या: (3)..... परिणामः आगतः । अहं

(4)..... अशीतिः प्रतिशतं अङ्कानि प्राप्तवान्, किन्तु इदं (5) ……भवानपि चिन्तितः

भविष्यति यत् संस्कृतविषये (6).....सुष्ठु अङ्कान् प्राप्तुं समर्थः न अभवम् | अद्यत:अहं अधिकम्

(7)……करिष्यामि । भवतः आशा अस्ति यत् (8) …….... आशीर्वादेन आगामि-वार्षिक परीक्षायाम्

अपि प्रतिशतं नवति: (9)..... प्राप्स्यामि । मातरम् - अग्रजं प्रति अपि मम चरणस्पर्शः कथनीयः ।

भवतः(10).....

राहुल:

मञ्जूषा: अभ्यासेन, प्रियपुत्रः दिल्लीनगरात्, परीक्षायाः, अहं, परीक्षायाम्, अभ्यासम्, ज्ञात्वा, अङ्कान्, नमो नमः

ख) मञ्जूषायाः सहायतया मित्रं प्रति लिखितं पत्रं पूरयत -

(1)—----------

इलाहाबादम्
दिनाङ्कः 3.9.20.....
(2) —----------

सप्रेम नमोनमः ।
अत्र (3)---------- तत्रास्तु। अप्रैलमासस्य (4)---------- तिथौ अस्माकं

परीक्षा समाप्ता (5) —----------। तदनन्तरम् (6)---------- पर्वतीयभ्रमणम् अस्माकं कृते

आयोजितम्। अयम् (7) —----------अतीव शिक्षाप्रदः भविष्यति। अस्मिन् अवसरे वयम् सर्वे (8)

—----------सङ्गतिम् अपि कामयामहे । अहम् (9)---------- प्रतीक्षां करिष्यामि ।

भवदीयं मित्रम्,
(10)—----------

मञ्जूषा-प्रियहर्ष, राकेशः, प्रयाग भवनम् भवताम्, कुशलम्, भविष्यति, पञ्चम्याम्, कार्यक्रमः, तव, पञ्चदिनपरिमितम्।

प्रश्न 3

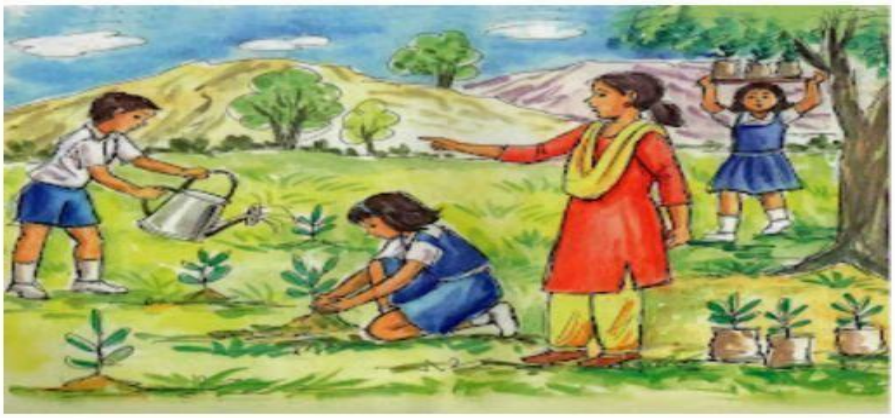

- क) चित्रं दृष्ट्वा मञ्जूषायाः सहायतया पञ्चवाक्यानि लिखन्तु -

मंजूषा- छात्राः, वनस्य, महिला, रोपयन्ति, पर्वताः, पादपान्, आकाशे, सिञ्चति, मेघाः, दृश्यन्ते ।

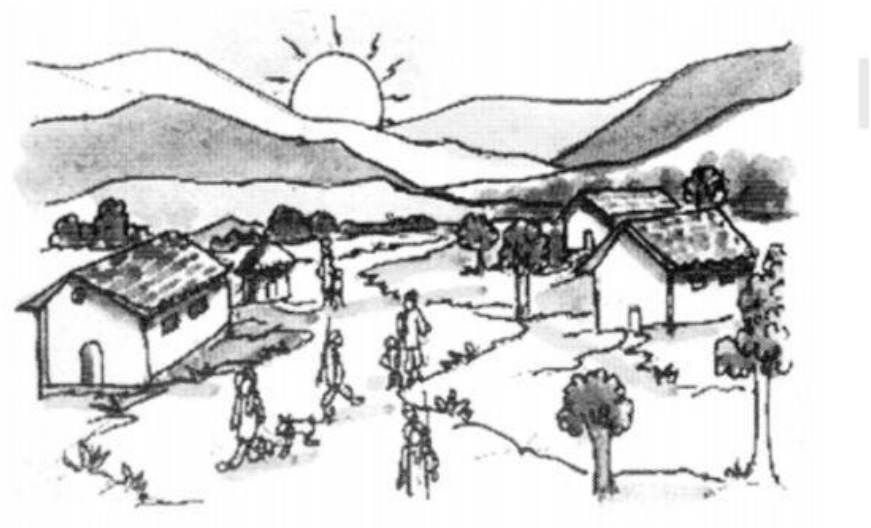

ख) चित्रं दृष्ट्वा मञ्जूषायाः सहायतया पञ्चवाक्यानि लिखन्तु -

मञ्जूषा- पर्वताः, गृहाणि, पर्वतीय, सूर्यः, उदयति, ग्रामस्य, ग्रामीणाः, जनाः, सामान्याः, वृक्षाः ।

नोट **-** परोपकार ,विद्या ,परिश्रम ,सत्सङ्गति पर आधारित कोई चार श्लोक भावार्थ सहित **A- 4** साइज़ शीट पर लिखें **|**

DAV PUBLIC SCHOOL, SAINIK COLONY, SECTOR 49 FARIDABAD
SESSION-2023-24
HOLIDAY ASSIGNMENT
SUBJECT-COMPUTER
CLASS-VIII

1. Name the latest Web Browser. Draw the icons, Explain it.
   (Write the name of the lnventers, Years and Details on A4 size sheet)

2. Paste pictures of different Wired and Wireless Network Technology and explain their description on A4 size sheet.

3. MAKE a computer dictionary on A4 size sheet. With atleast 4-5 terms .

4. Practice HTML Coding.

(COMPILE ALL A4 SIZE SHEET IN A FOLDER)

ENJOY SUMMER VACATIONS WITH ALL PRECAUTIONS OF COVID

All THE BEST !

Art Holiday Assignment Class VIII **SESSION 2023-24**

Dear Students,

Make a GOND painting (Traditional Folk Art of India) Prepare a border and add design , Draw a bird/animal/tree etc .Use bright colors to paint the figures Then, draw a black outline.With the help of small lines, dots or dashes using sketch pens or white uniball pen over paint and give detailing/ texture to create an overall effect.

**We are requesting all the students to donate a holiday homework painting frame. This is a voluntary donation ,and we encourage each student to participate in this initiative to make it a grand success. Please bring the frame to school after summer vacation and submit it to the art teacher. We will collect all the frames and hand them over to the school,who will use them to display around school corridors.*

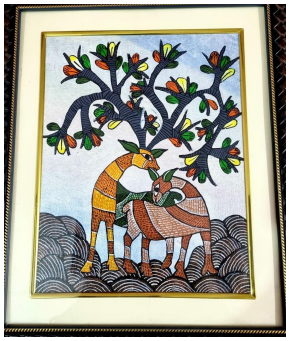

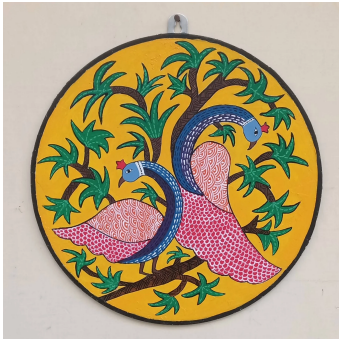

Some examples:We have attached some tutorials and examples of paintings.

Note : Grading will be done on holiday homework.

कक्षा : आठवीं विषय : नैतिक शिक्षा

अवकाश कार्य

प्र. 1 ओउम् ध्वज की निम्न पंक्तियों का अर्थ लिखो :

इसी ध्वजा को लेकर कर में, भर दें वेद-ज्ञान घर-घर में।
सुभग शान्ति फैले जगभर में, मिटे अविद्या की अँधियारी।।

प्र. 2 निम्न दोहे का अर्थ लिखो :

ओम् नाम सबसे बड़ा, इससे बड़ा न कोय, जो इसका सुमिरन करे, शुद्ध आत्मा होय।।
जवहि नाम हिरदय धरयो, भयो पाप को नास, जैसे चिनगी आग की, पड़ी पुराने घास

प्र.3 आत्मा-बोध कविता की निम्न पंक्तियों का भावार्थ लिखो :

शंकरादि नित्य नाम जो जपे विसार काम। तो बने विवेक-धाम, मुक्ति क्यों न होगी।

प्र.4 गीता के निम्न श्लोक का अर्थ लिखो :

वासांसि जीर्णानि यथा विहाय, नवानि गृहणाति नरोऽपराणि
तथा शरीराणि विहाय जीर्णान्यानि, संयाति नवानि देही।

प्र.5 ओउम् नाम की महिमा से संबधित किन्ही आठ विशेषताओं को लिखोः

नोट : ए-4 शीट पर ओउम् ध्वज का चित्र बनाओ और इसको कलर करो।